Lower notes are written in the **BASS CLEF**.

The bass clef sign looks like this: 𝄢

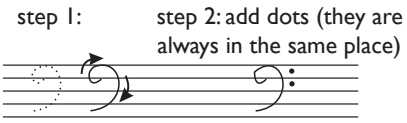

Here is how to draw a **BASS CLEF**.

3.

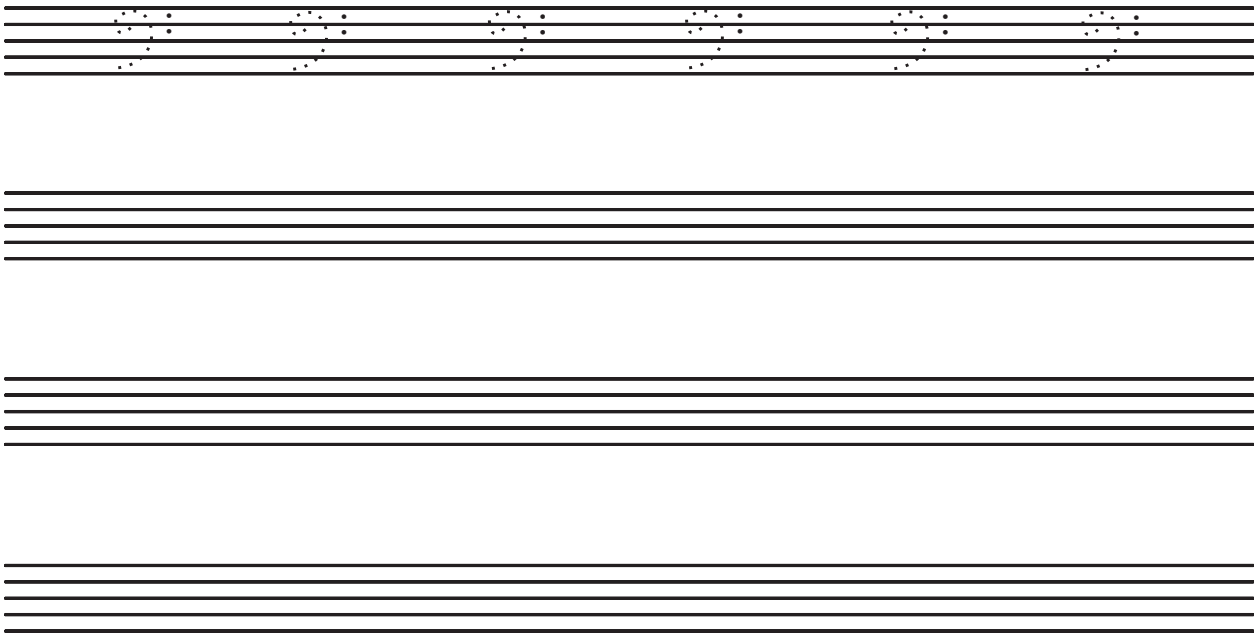

Draw six bass clefs on each staff below.

POP QUIZ

a. Music is written on a __ __ __ __ __ of five lines and the four spaces between those lines.

b. Higher notes are written in the __ __ __ __ __ __ CLEF.

c. Lower notes are written in the __ __ __ __ CLEF.

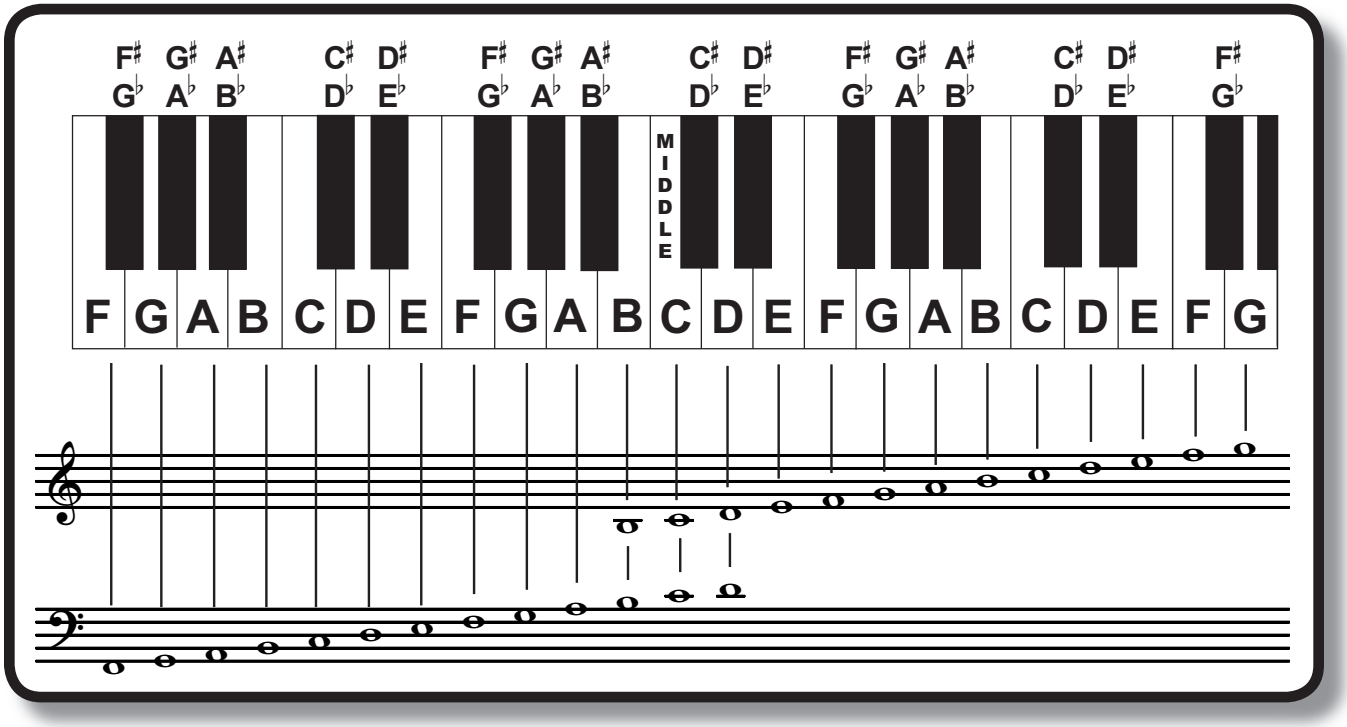

NOTES are *symbols* placed **ON** the lines and **IN** the spaces of the staff. Notes represent musical *sounds* called **PITCHES**. Each note has a name represented by one of the first seven letters of the alphabet: **A B C D E F G**. The names of the notes for each line and space of both **BASS** and **TREBLE CLEFS** are show below. Also shown is a picture of a piano keyboard, with the keys for each note labeled. A larger version of this chart is shown on page 2.

4.

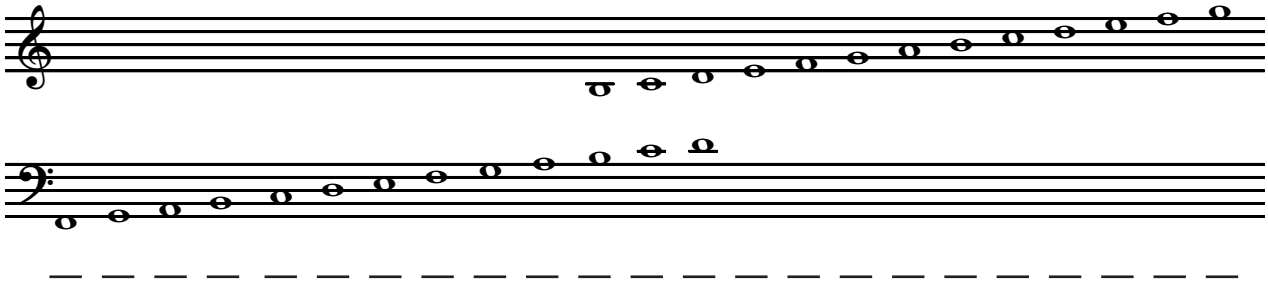

Which of the notes can you play on recorder? Mark those notes with an **R** below.

5.

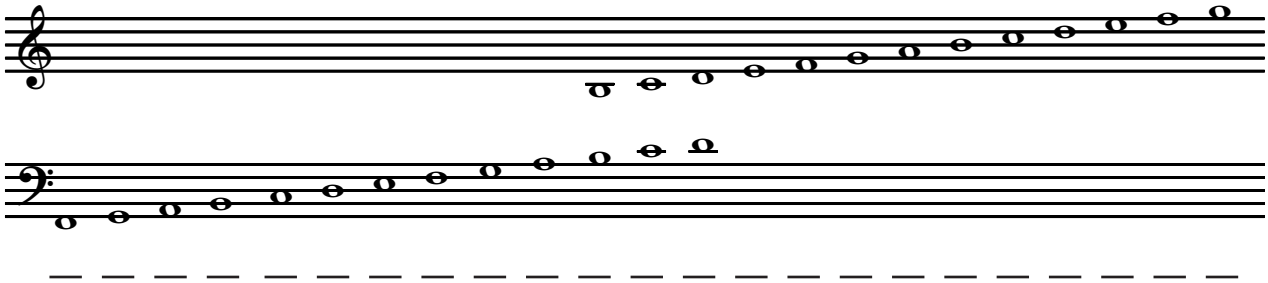

Which of these notes can you sing? Mark those notes with an **S** below. Your teacher will help you do this part.